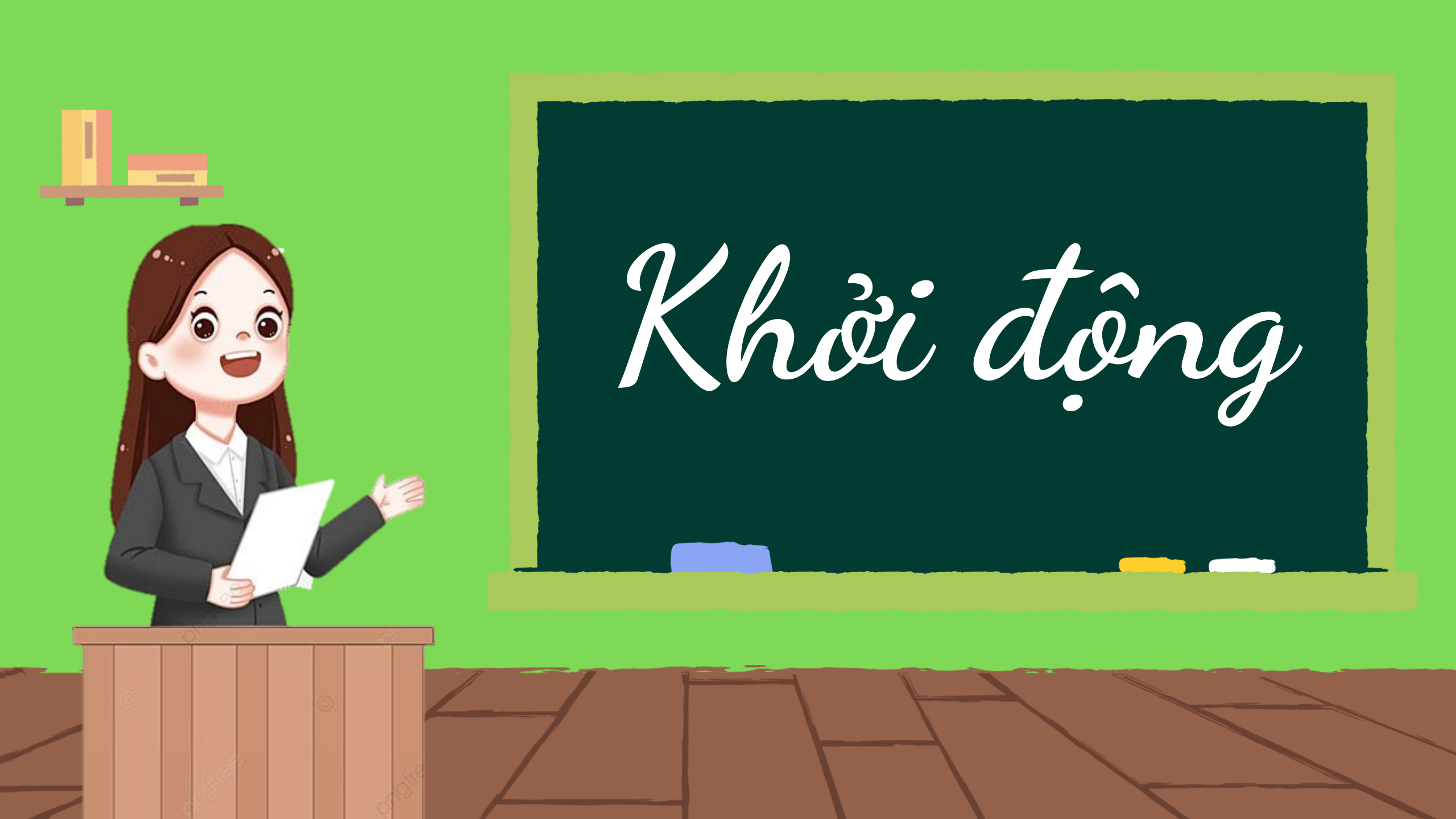
Khởi động

XÂY NHÀ CHO THỎ

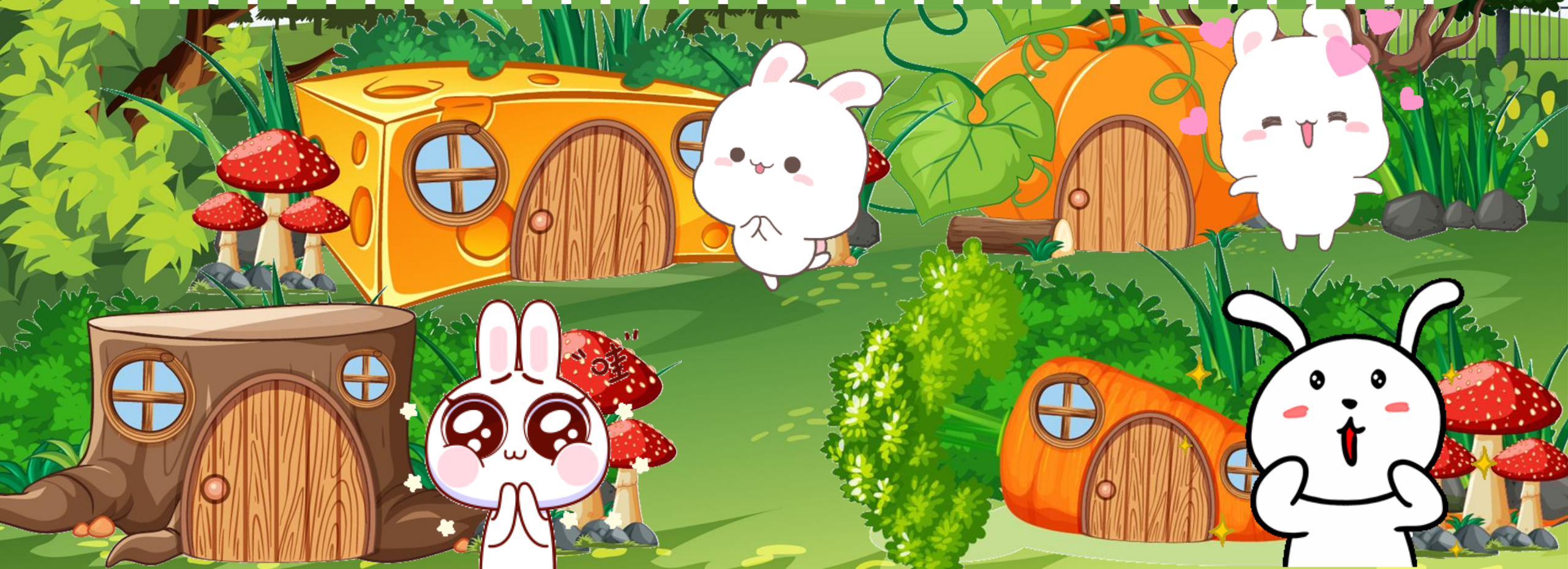

01 02 03 04

Học tiếp

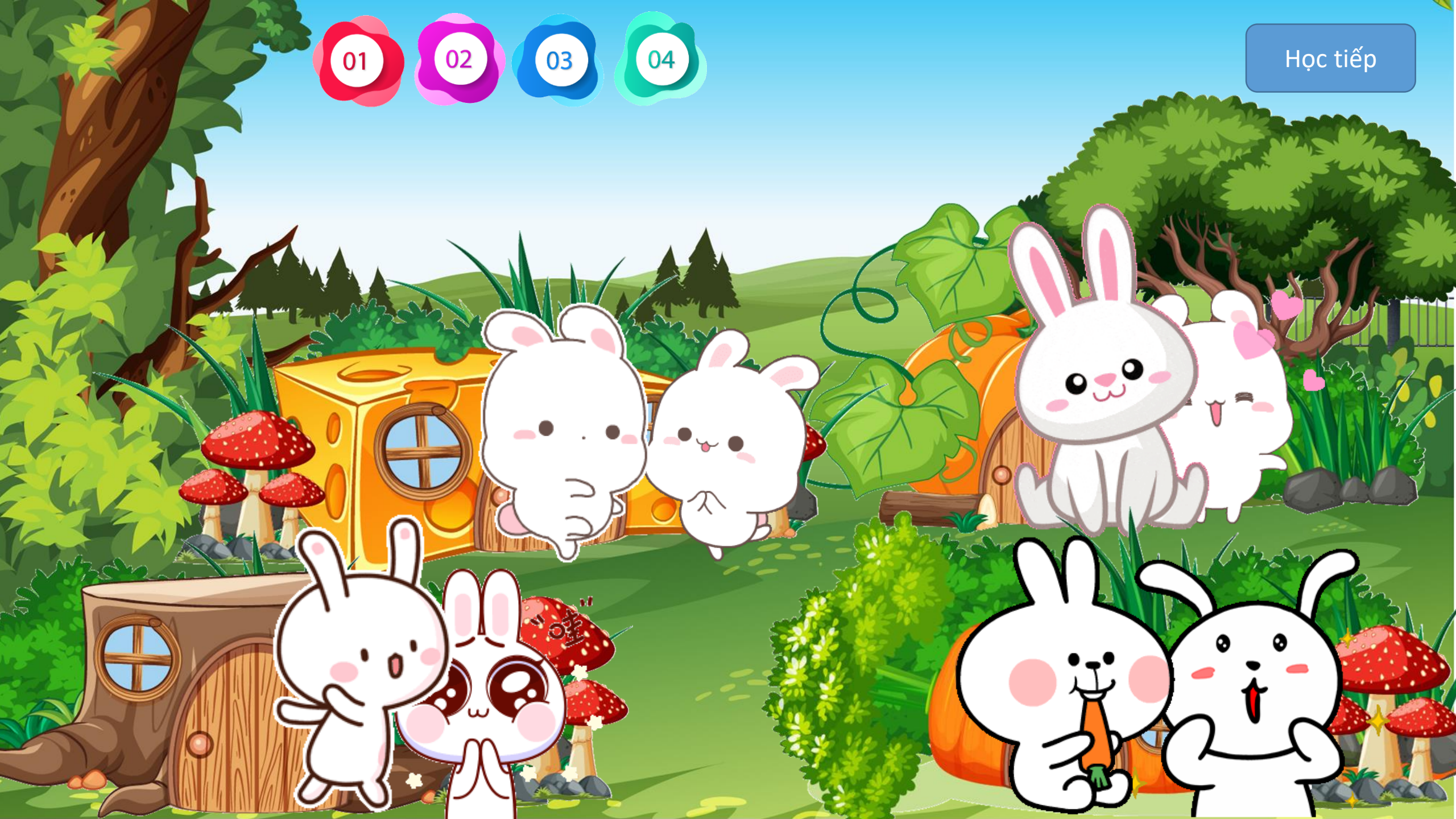

1. Điền dấu thích hợp: <, >, :

3...?...4

A. <

B. >

C. =

2. Điền dấu thích hợp: <, >, :

2...?...1

A. <

B. =

C. >

3.

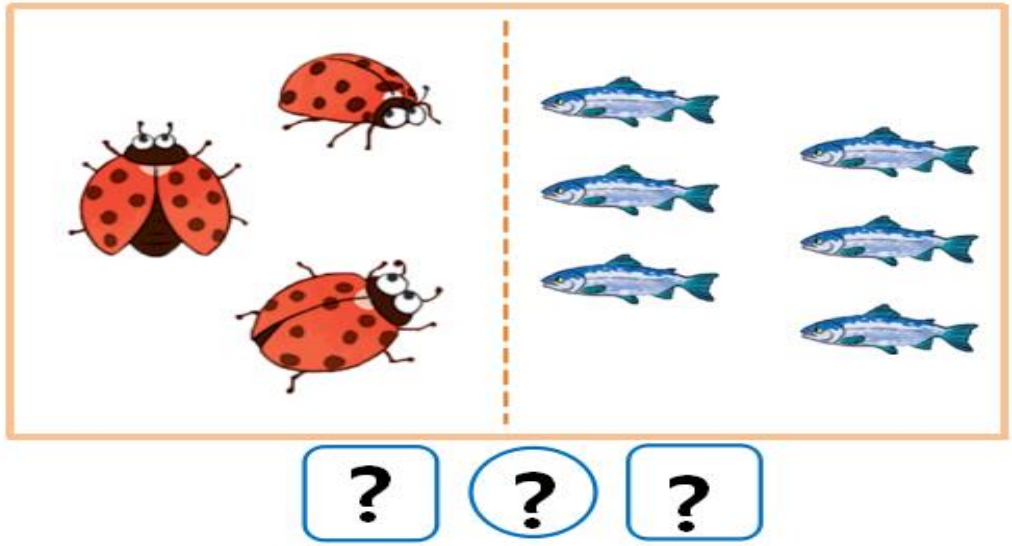

Lựa chọn phép tính đúng

A. 3 < 4

C. 4 < 6

B. 3 < 6

D. 3< 5

4.

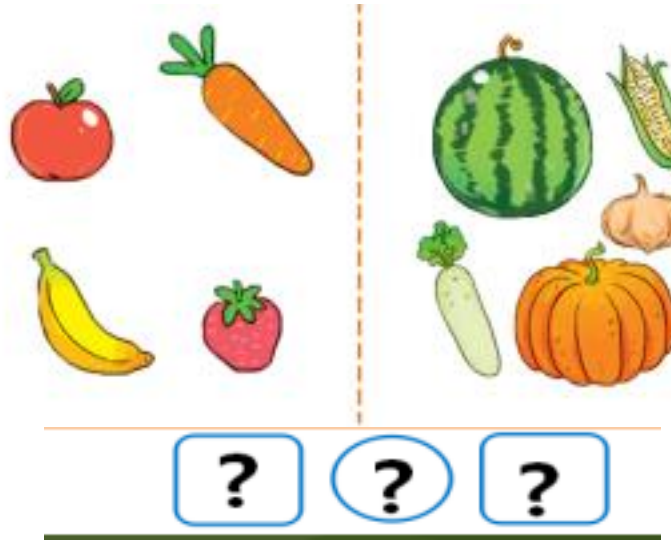

Lựa chọn phép tính đúng

A. 3 < 5

C. 4 > 5

B. 4 < 5

D. 3 > 5

KẾT NỐI TRI THỨC
VỚI CUỘC SỐNG

Bài 5

MẤY VÀ MẤY

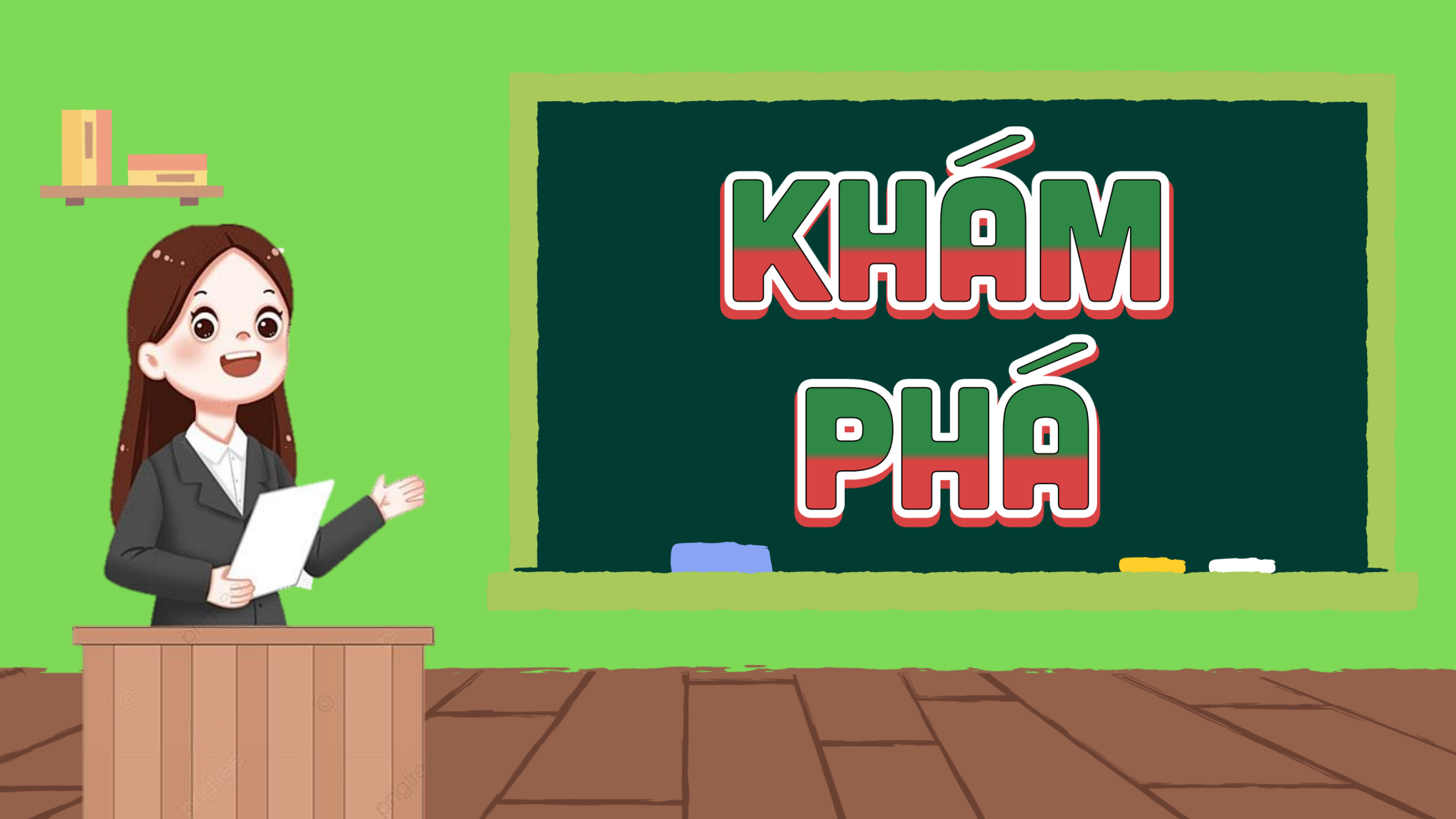
KHÁM
PHÁ

Khám phá

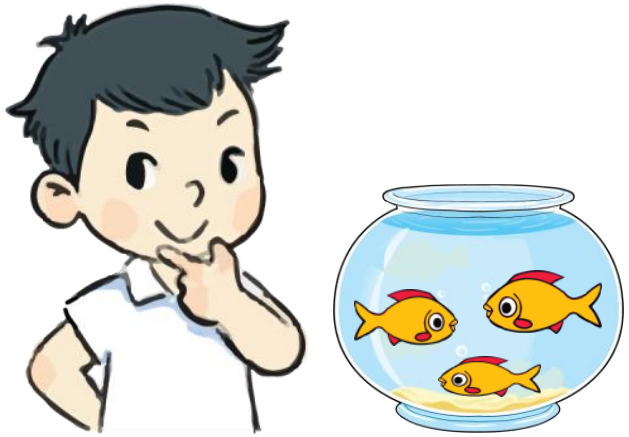

Nam có: 3

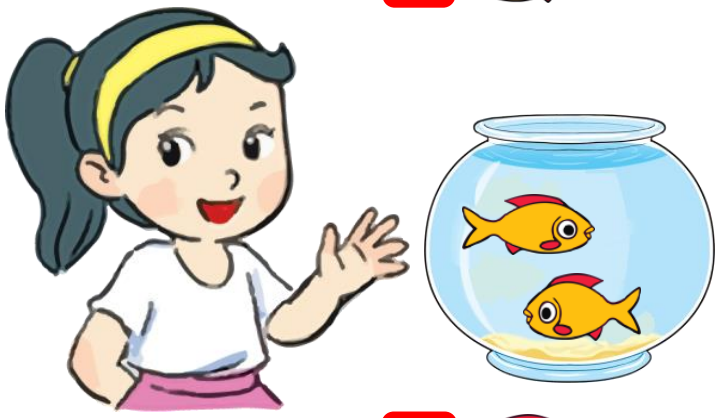

Mai có: 2

3 và 2 được 5

Khi đếm số cá ở cả hai bể, ta đã thực hiện “gộp số”.

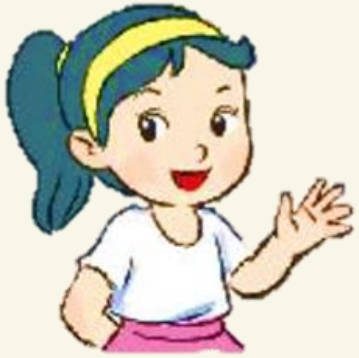

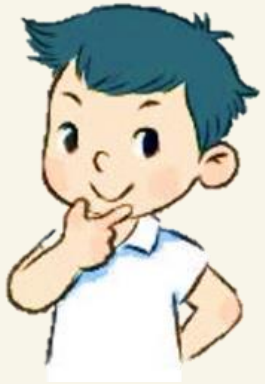

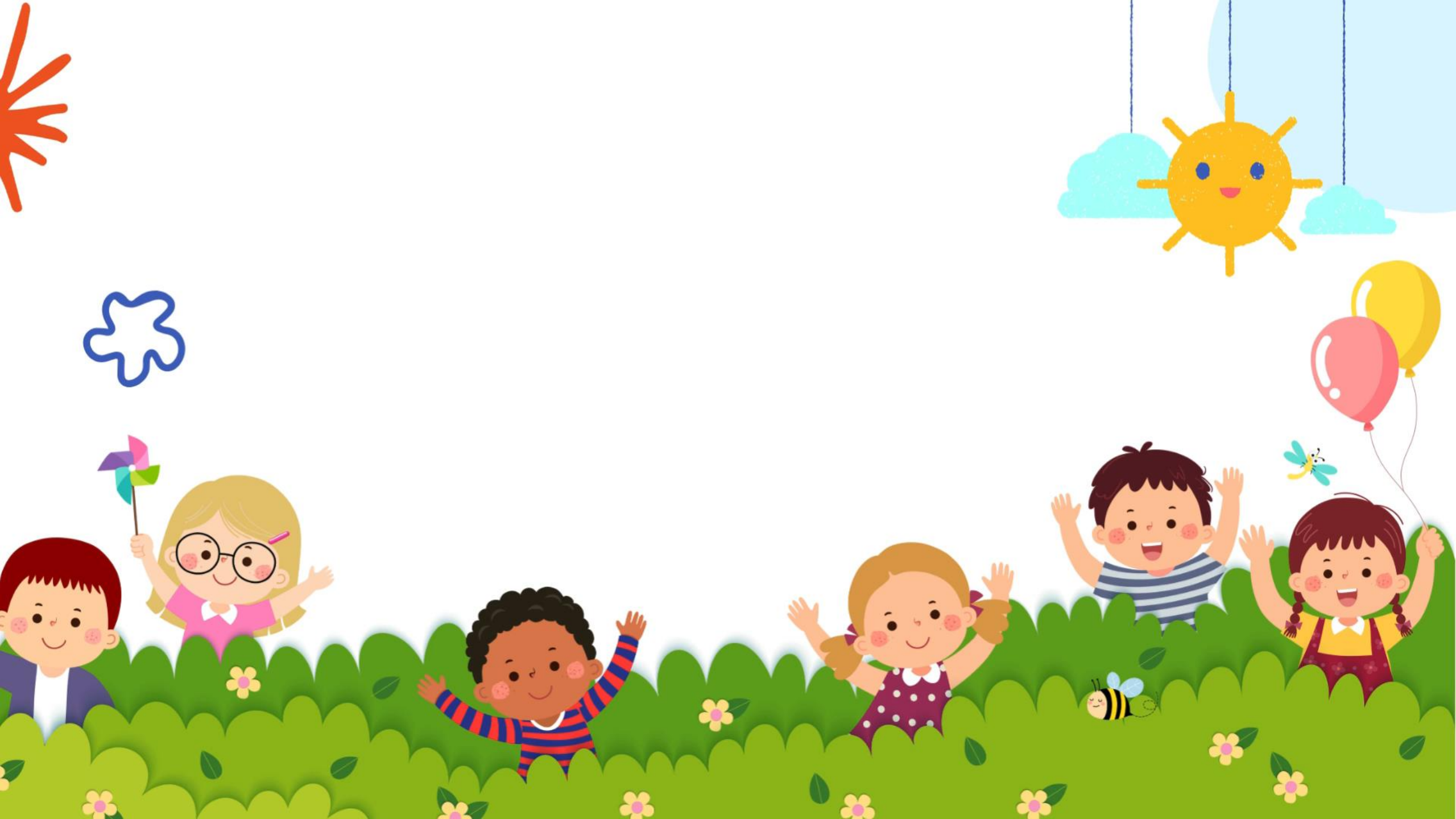

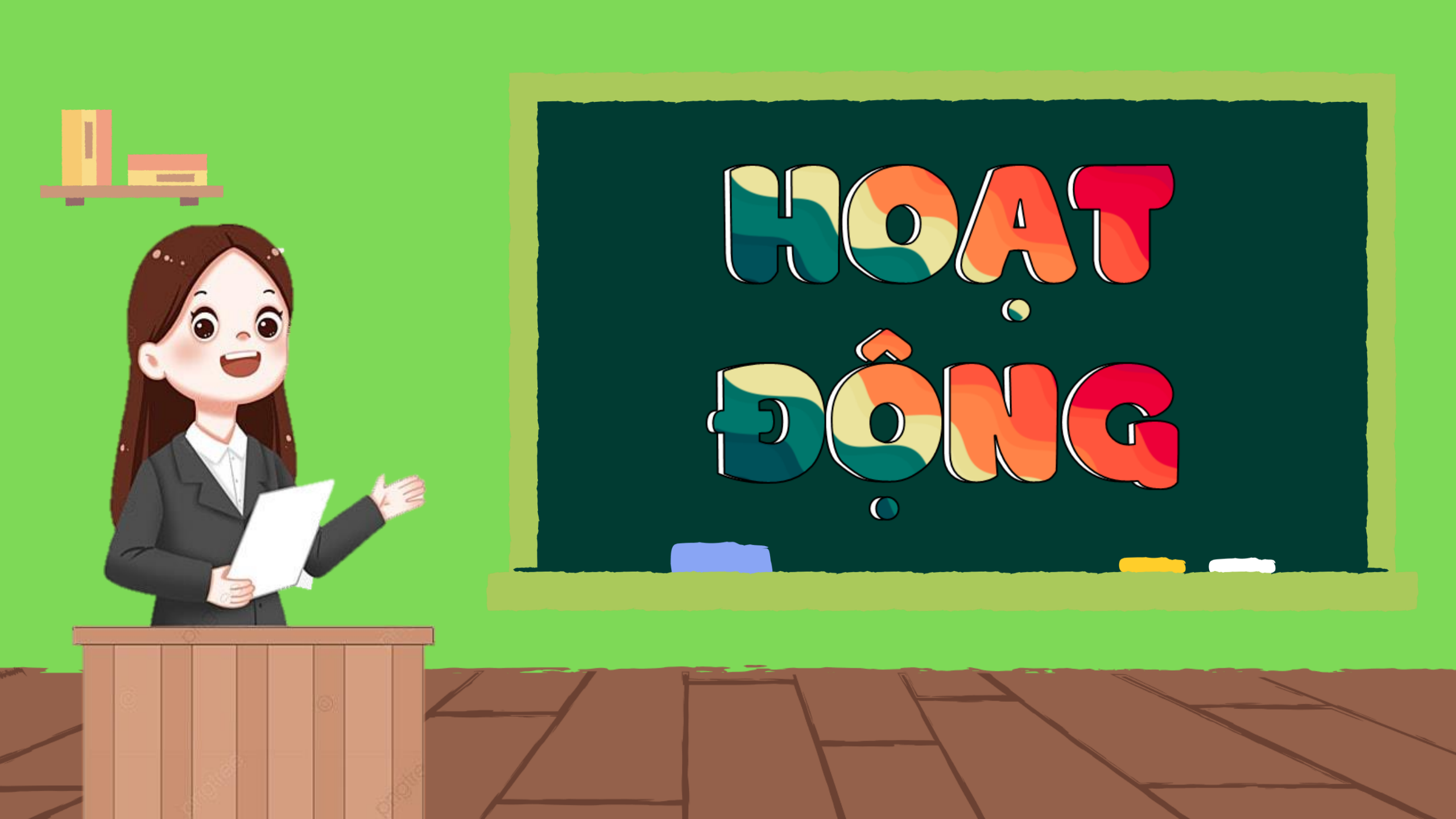
HOẠT
ĐỘNG

1 Số?

a)

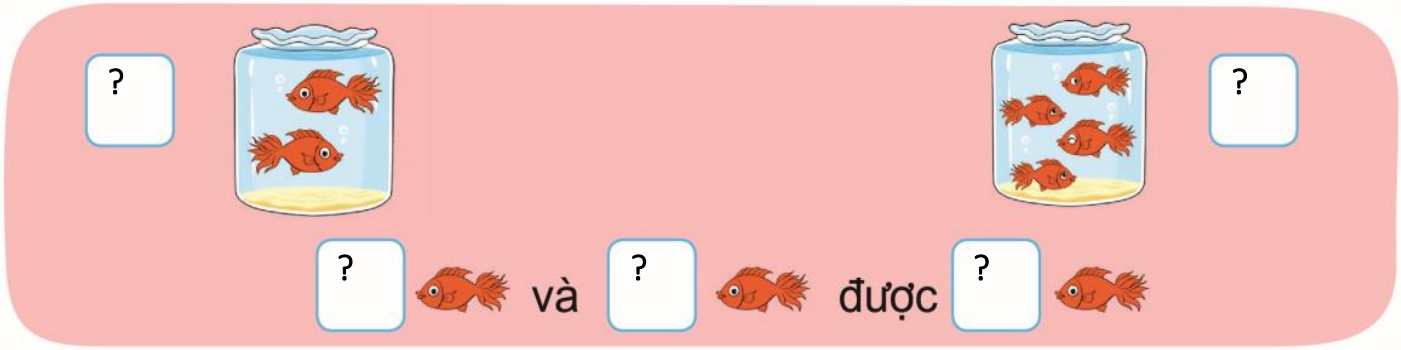

b)

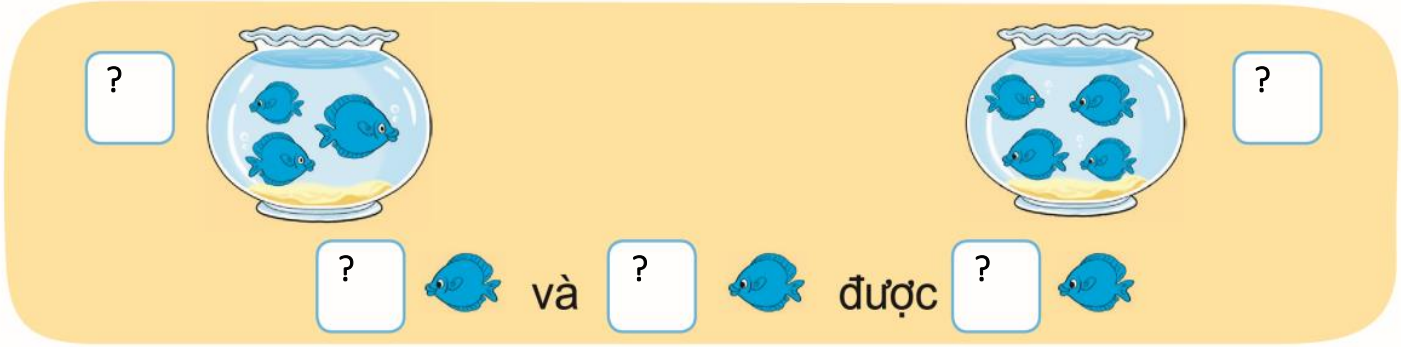

c)

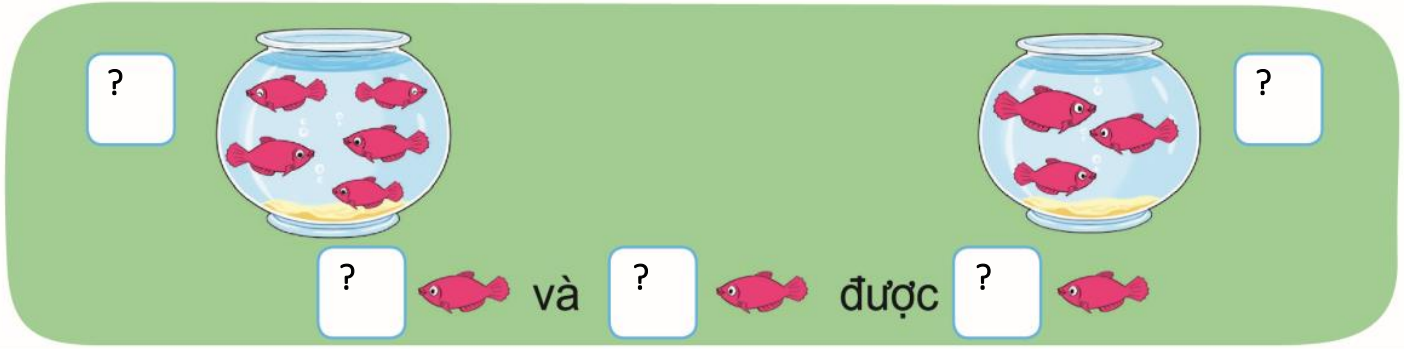

a)

2 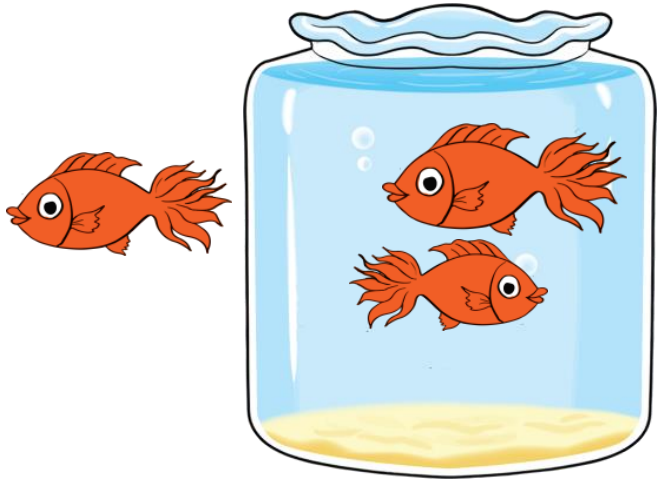

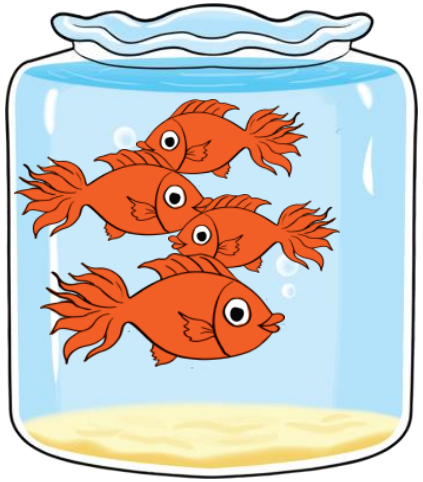 4 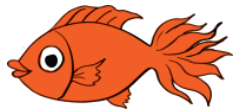

2 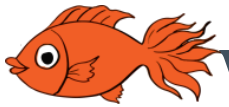 và 4 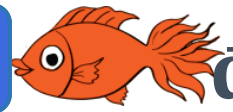 được 6 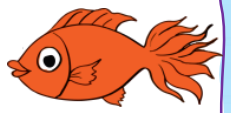

b)

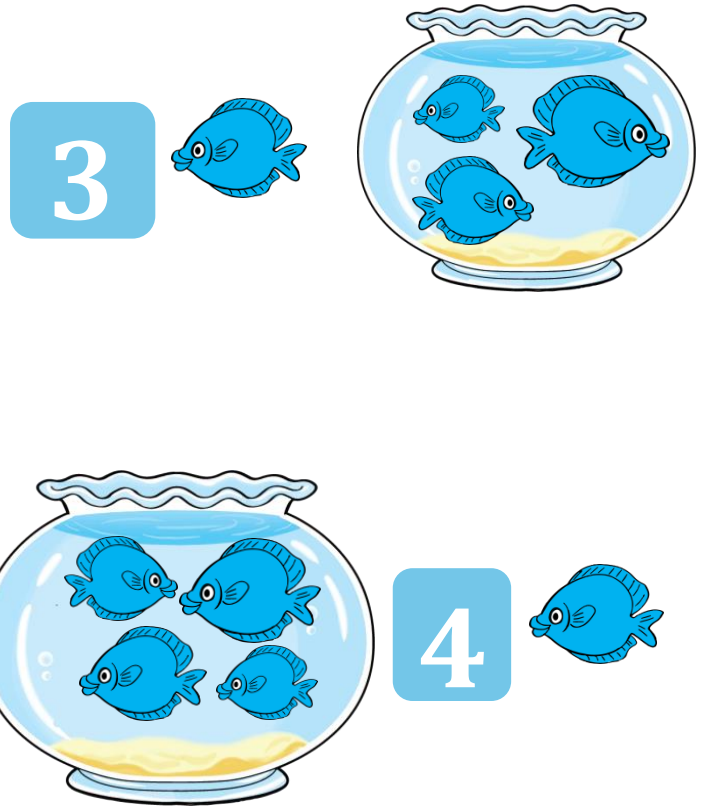

3 và 4 được 7

c)

5 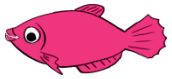 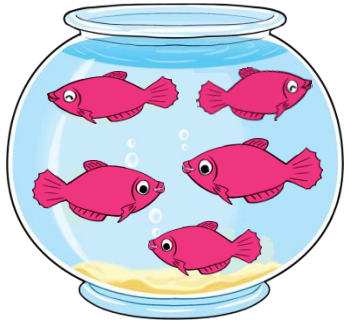

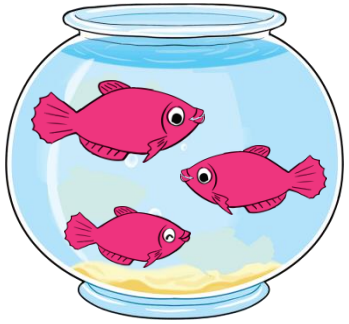 3 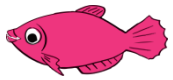

5 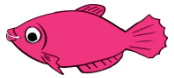 và 3 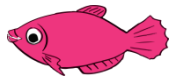 được 8 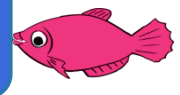

2 Số?

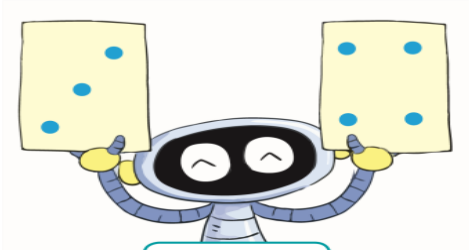

?

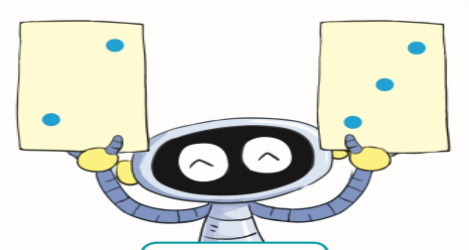

?

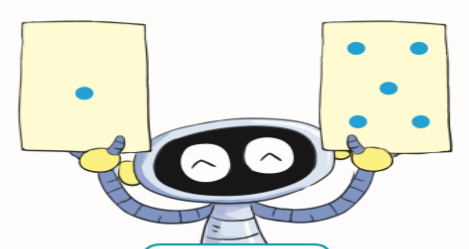

?

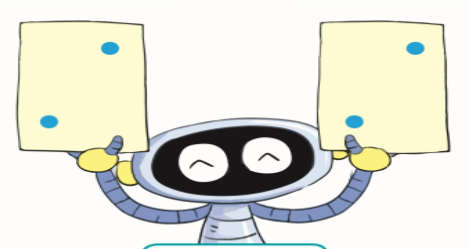

?

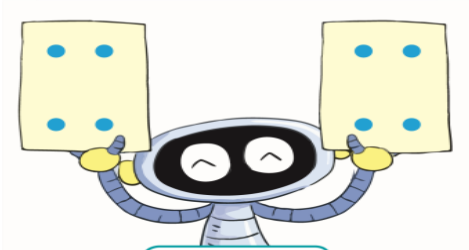

?

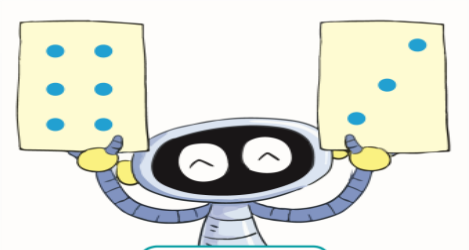

?

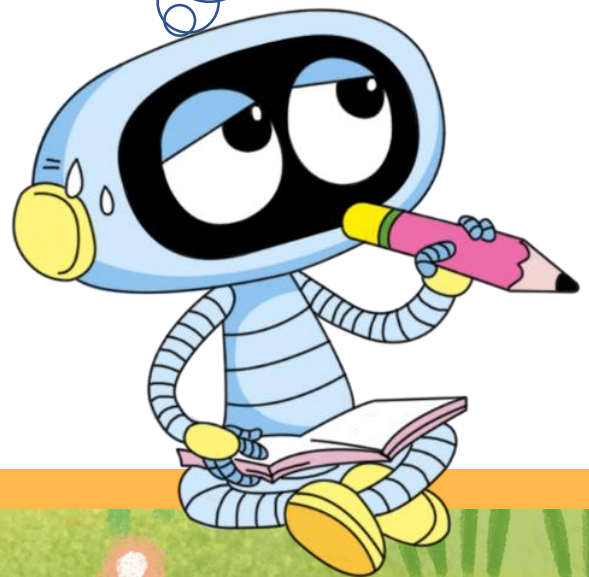

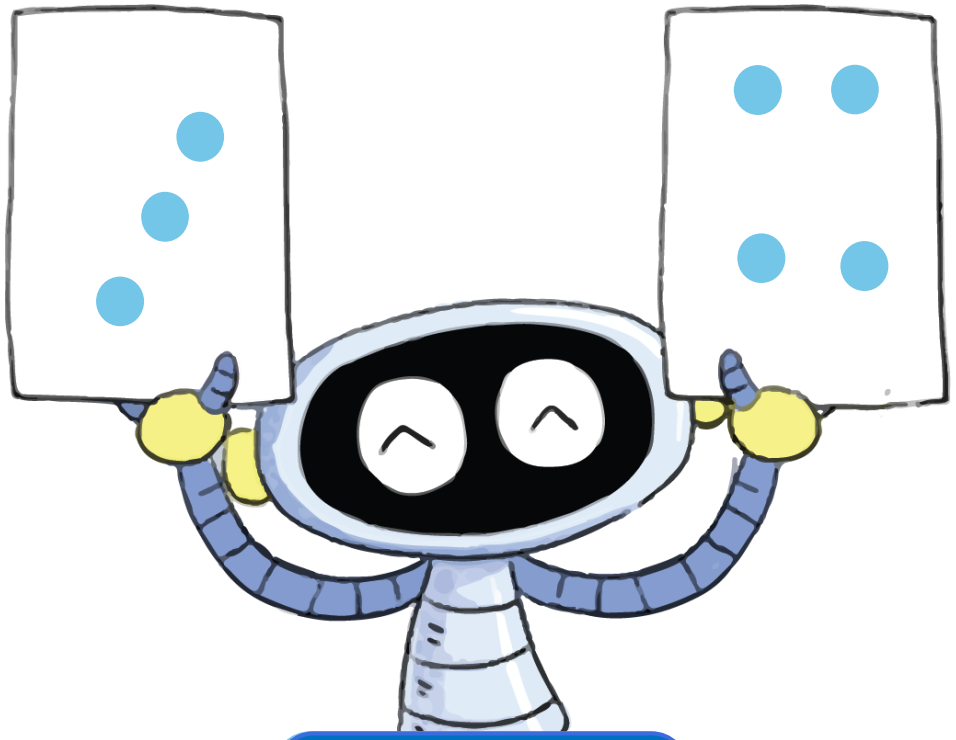

hoạt động

Đố các bạn có bao nhiêu chấm bi trong hình?

7

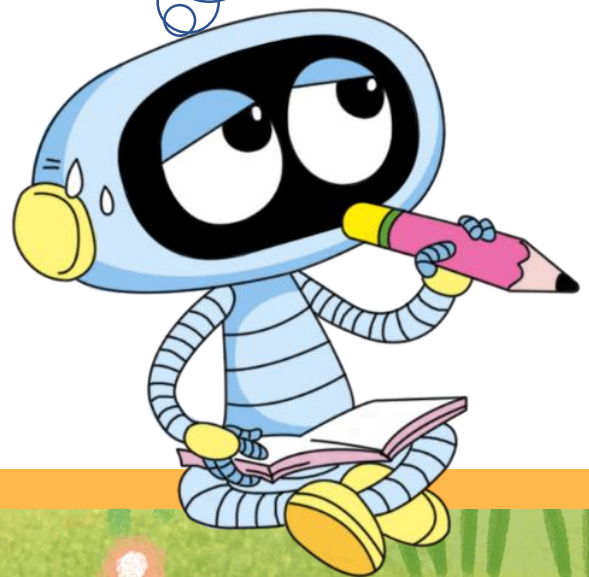

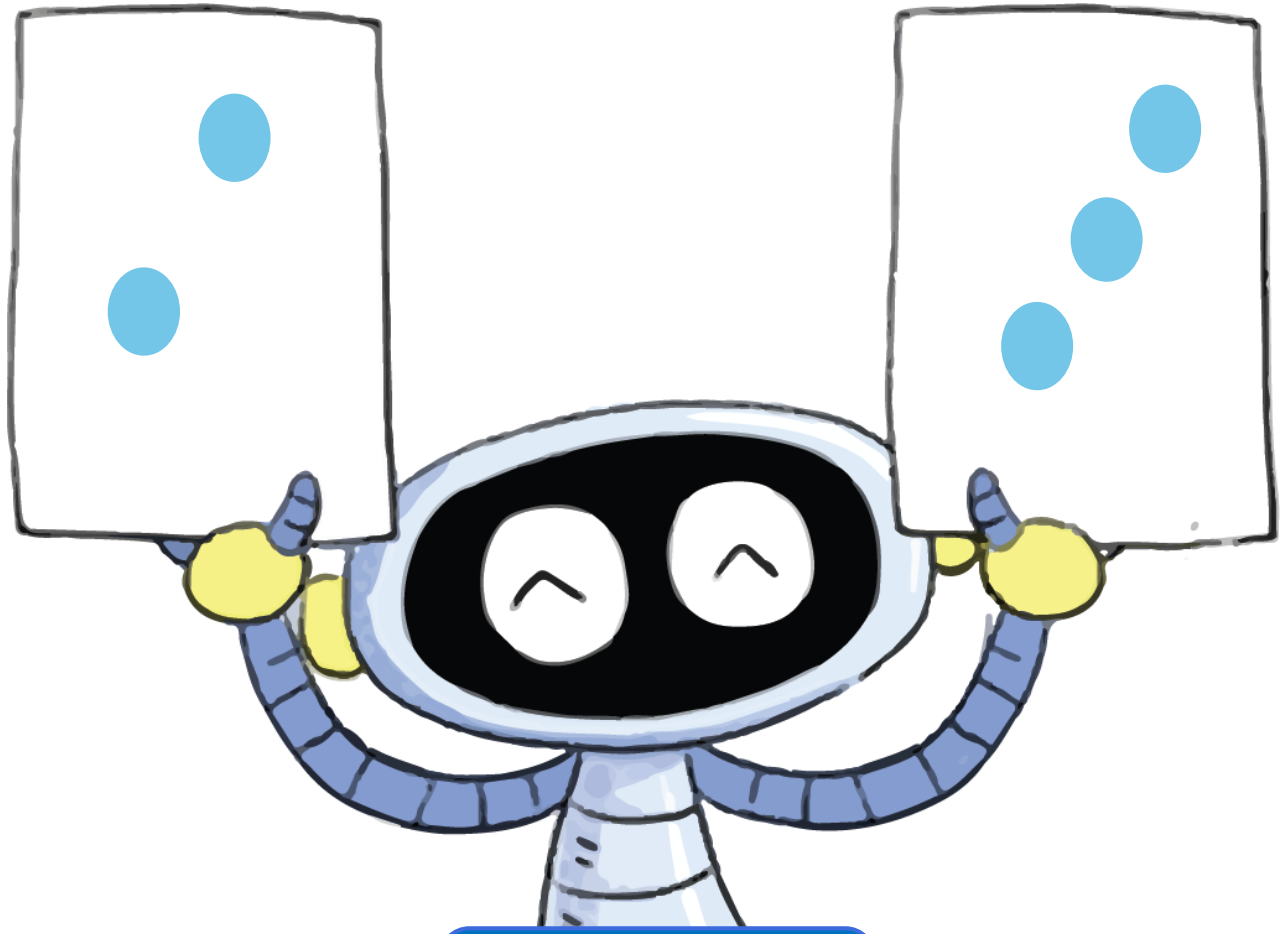

hoạt động

Đố các bạn có bao nhiêu chấm bi trong hình?

5

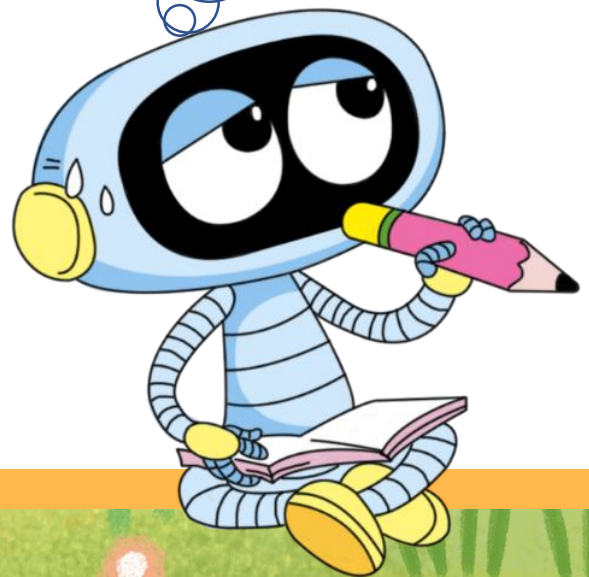

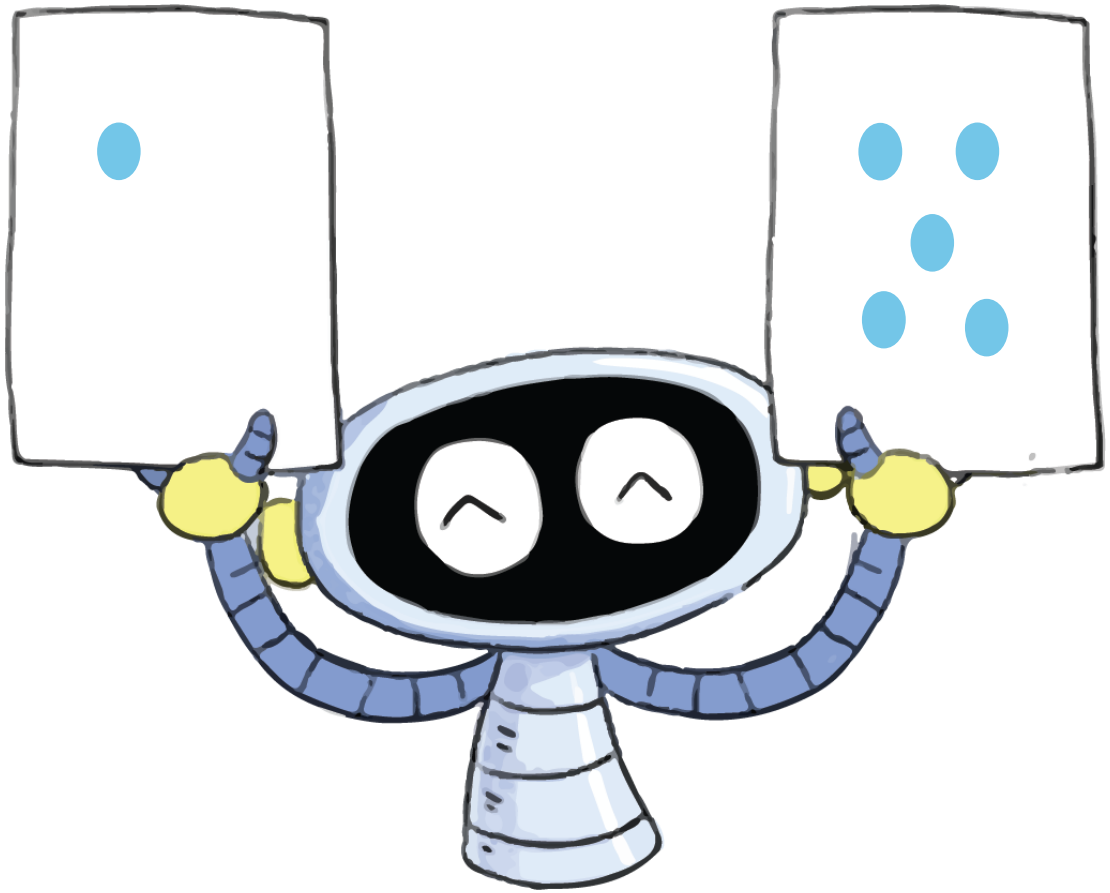

hoạt động

Đố các bạn có bao nhiêu chấm bi trong hình?

6

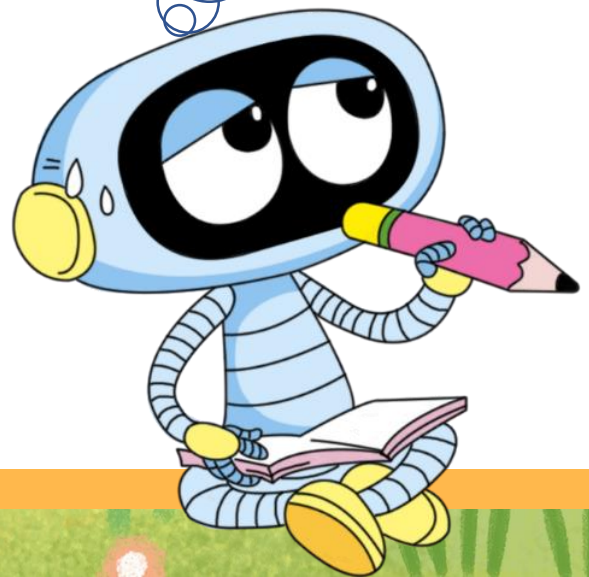

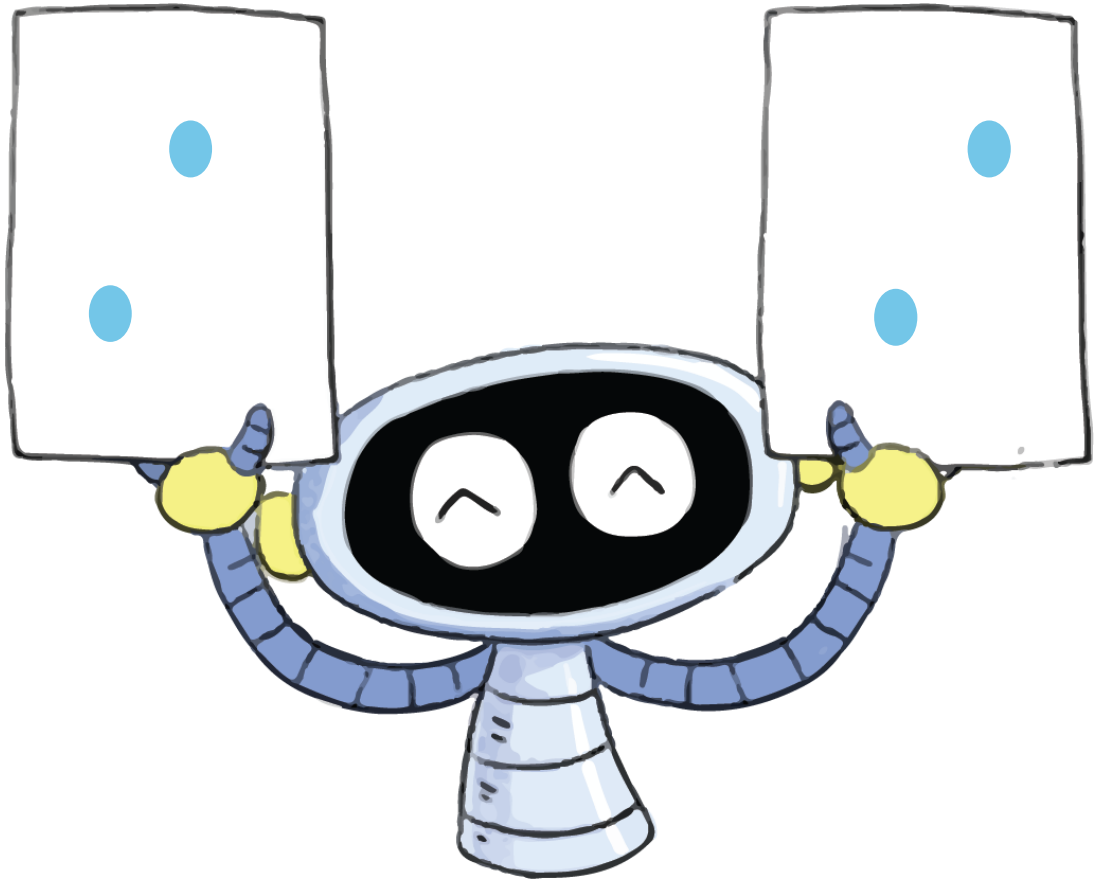

hoạt động

Đố các bạn có bao nhiêu chấm bi trong hình?

4

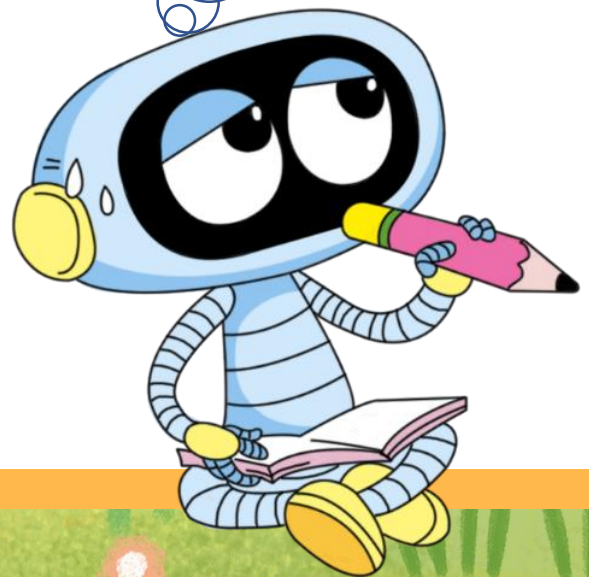

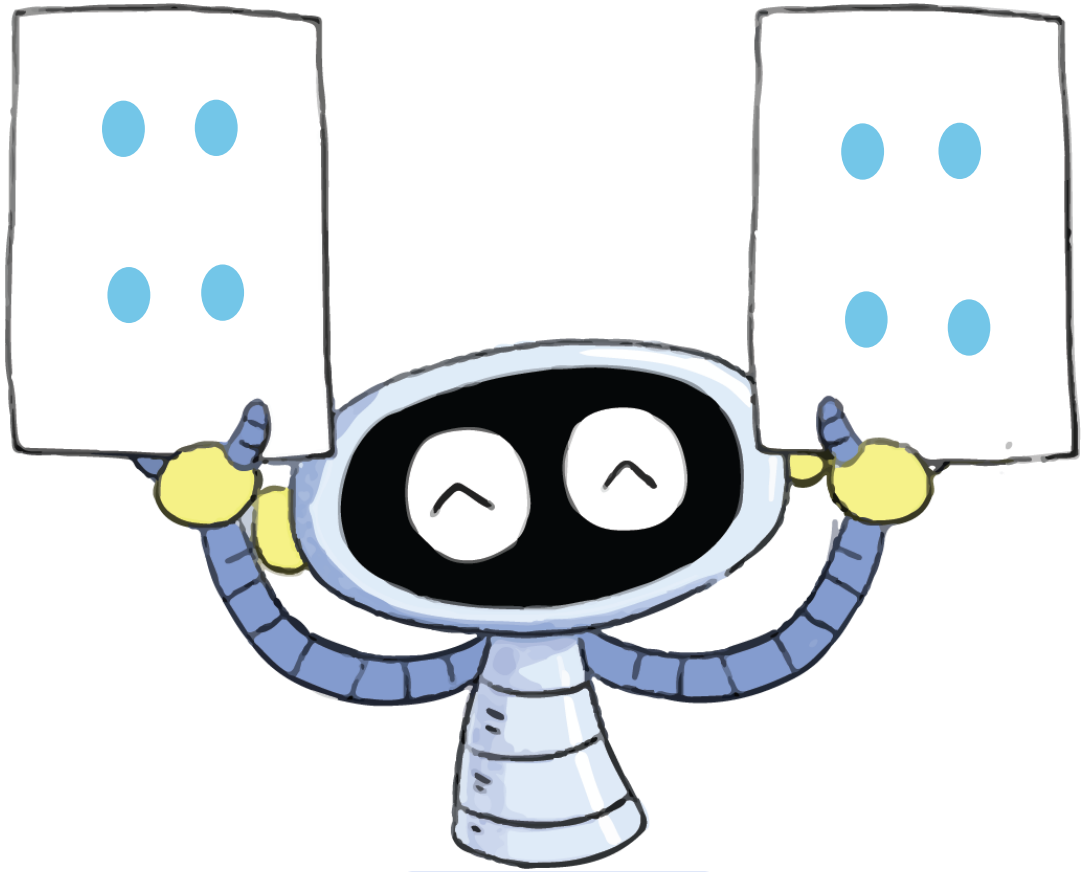

hoạt động

Đố các bạn có bao nhiêu chấm bi trong hình?

8

hoạt động

Đố các bạn có bao nhiêu chấm bi trong hình?

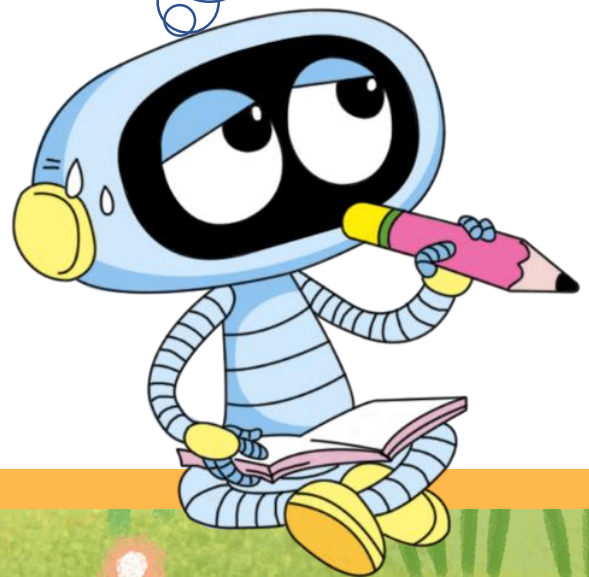

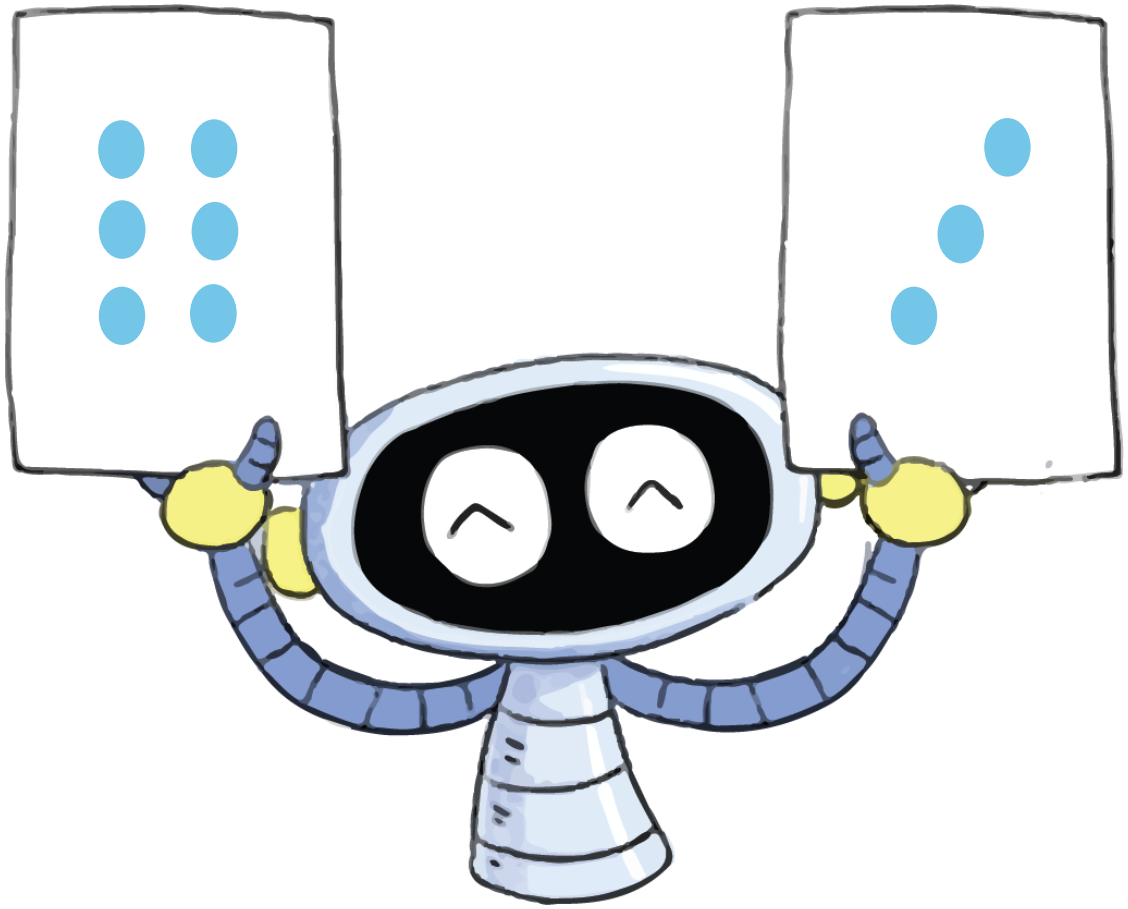

9

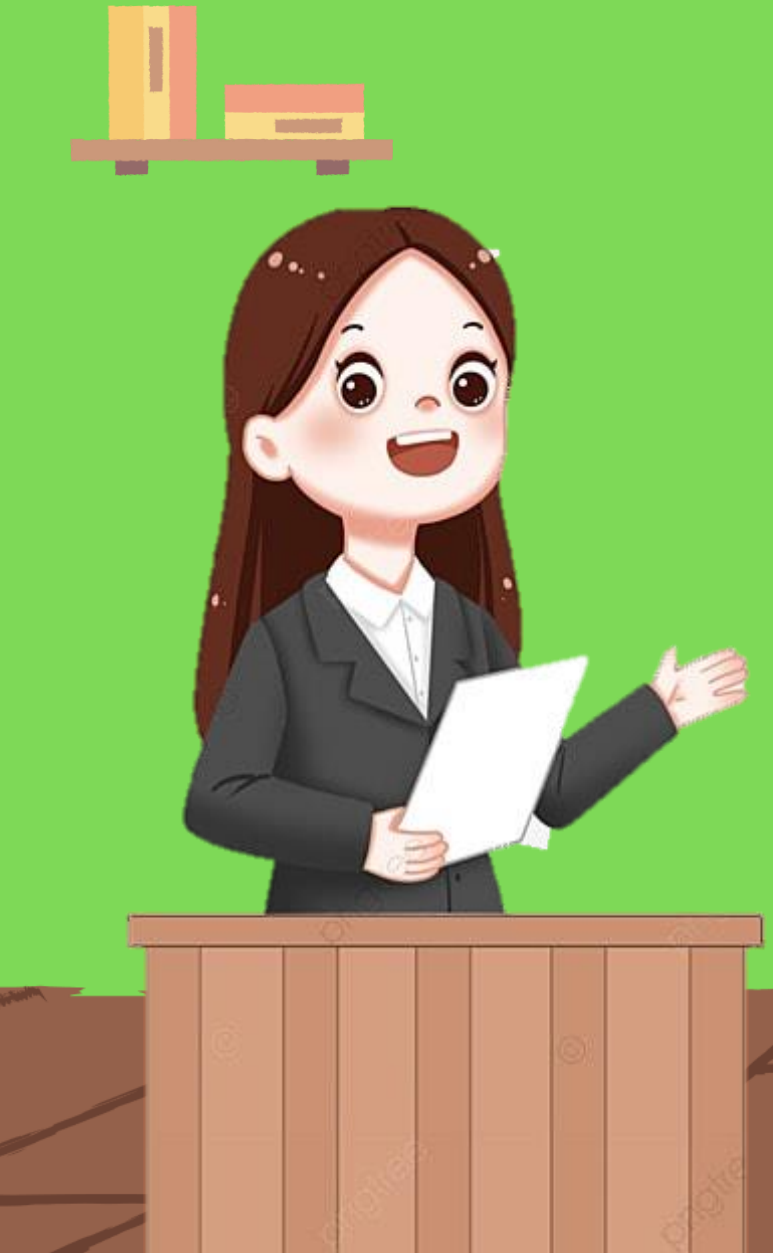

VẬN DỤNG

Trò chơi: Ong non tìm mật

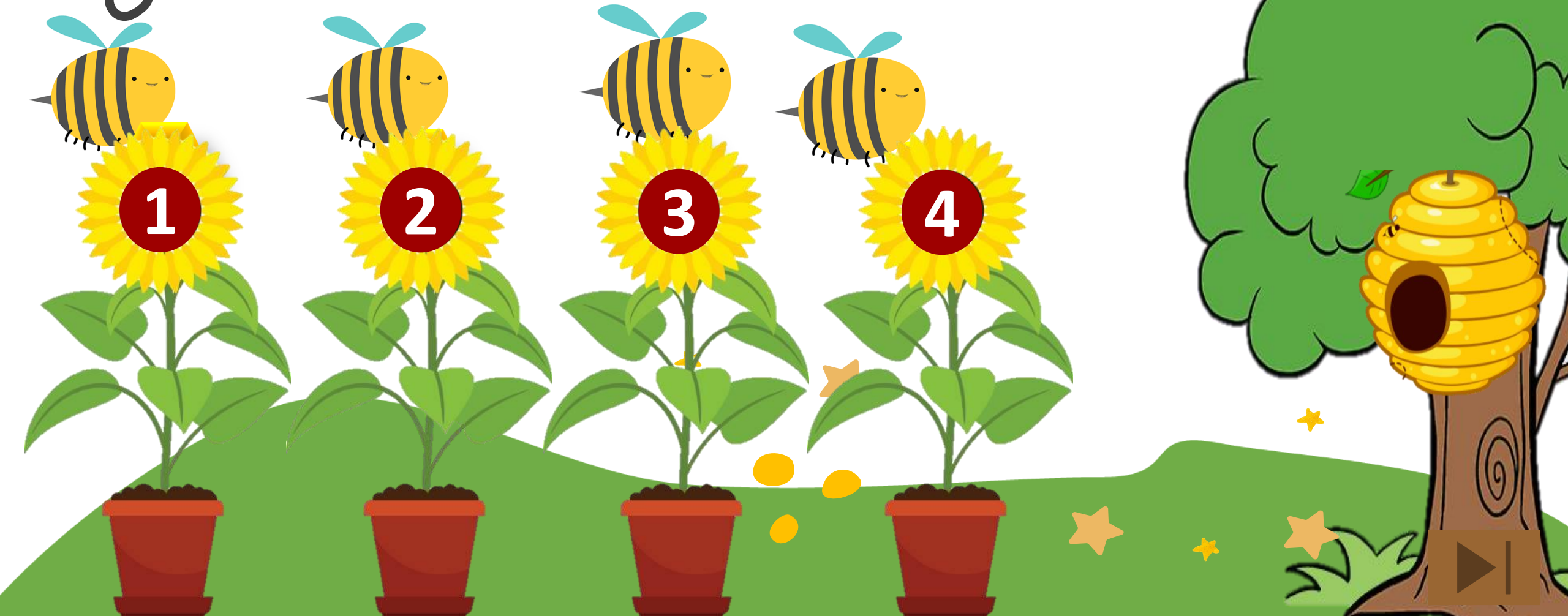

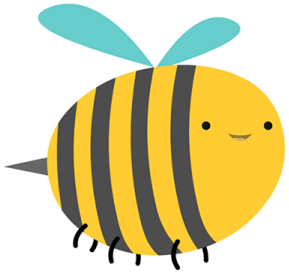

Có tất cả bao nhiêu quả bóng?

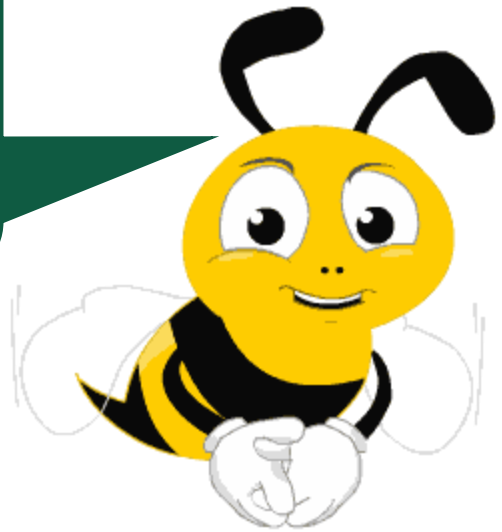

A. 5

B. 4

C. 6

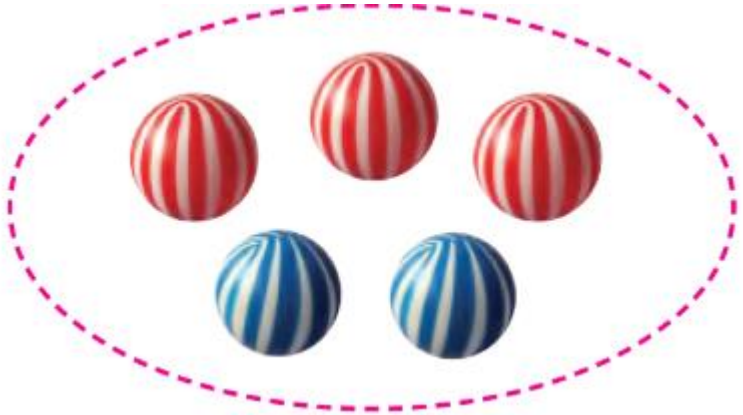

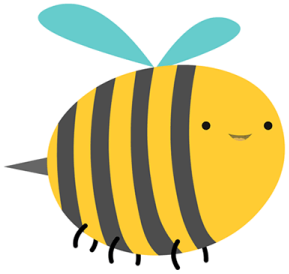

Có bao nhiêu cái kẹo?

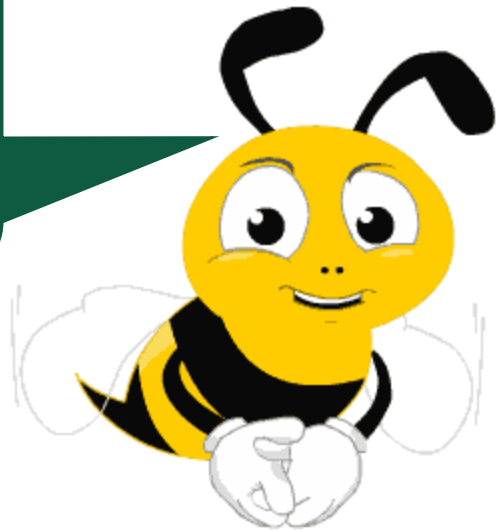

A. 2

B. 3

C. 4

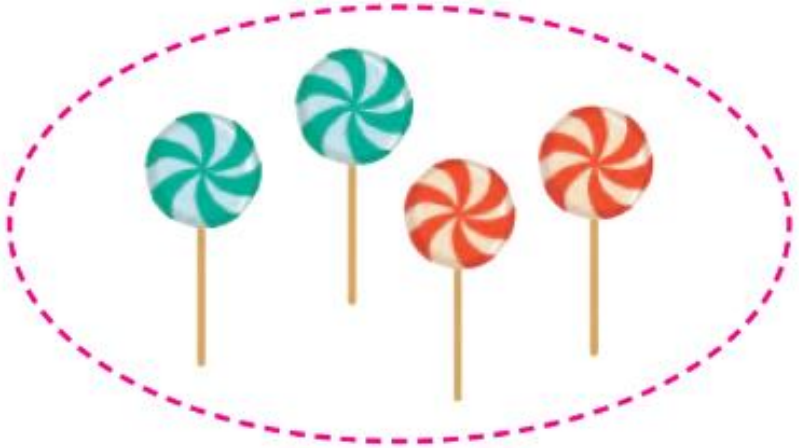

Có bao nhiêu vòng tròn?

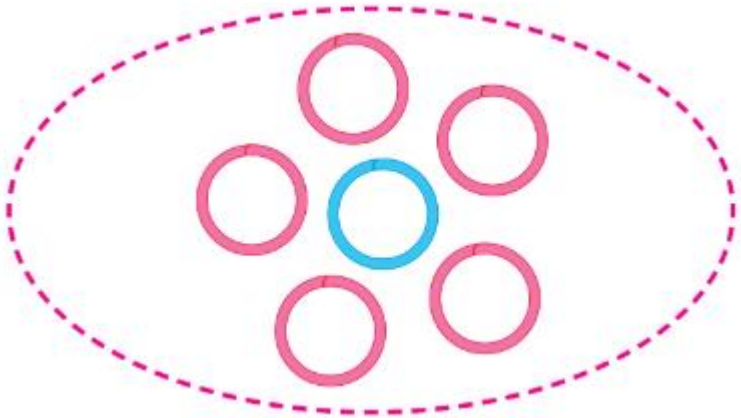

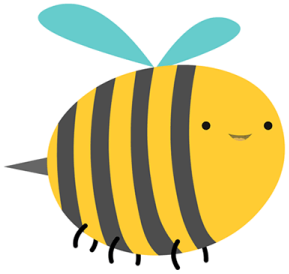

A. 4

B. 6

C. 5

Có bao nhiêu quả cà chua?

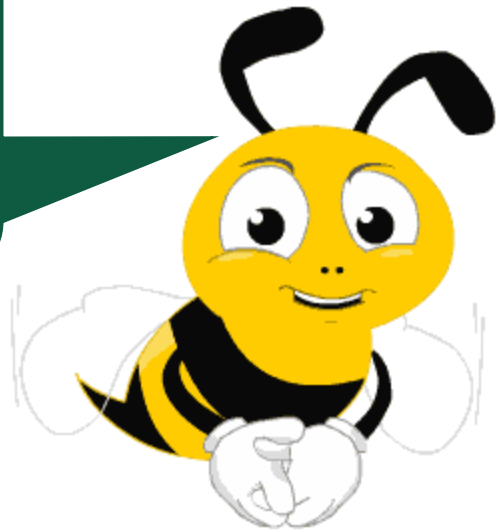

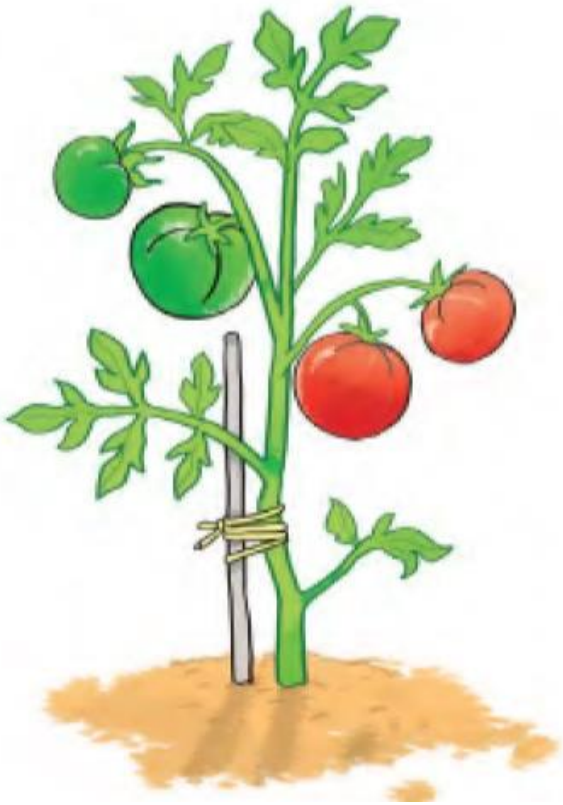

A. 5

B. 6

C. 4

Chào tạm biệt!

HƯƠNG THẢO
ZALO: 0972.115.126
Liên hệ trực tiếp em qua ZALO trên để tránh nhầm lẫn nick giả mạo
BÀI GIẢNG ĐIỆN TỬ